Pe rânduri și coloane, câteva înmulțiri

Name:

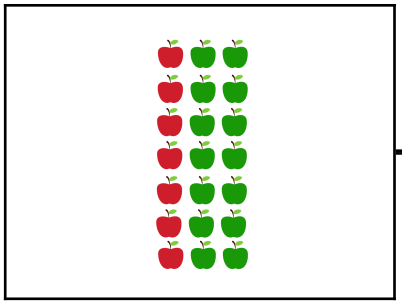

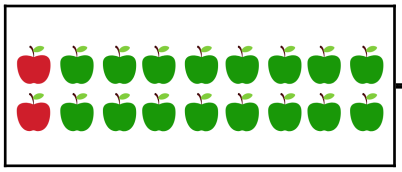

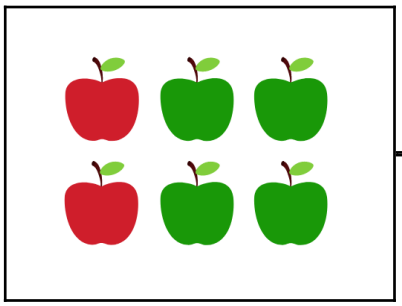

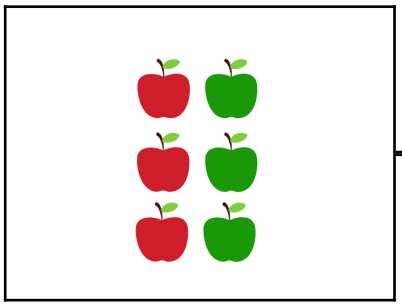

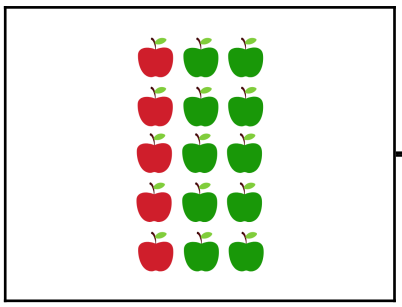

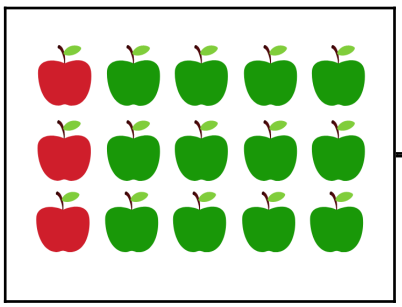

Draw a line to connect each pair of boxes

3 x 2

2 x 3

5 x 3

3 x 5

7 x 3

2 x 9